Hexham & District Motor Club

MTC 1 -STC 2 C.A.R.

MTC 1 @ 042 522½ Go via the following spot heights **ONLY**

269 196 229 222 212 187 263 STC 2 @ 030 549¼

RC1 What colour road are you on when you first cross grid line 06?

RC2 How many times do you use a white road in this section?

RC3 How many times do you use the A68 in this section?

Hexham & District Motor Club

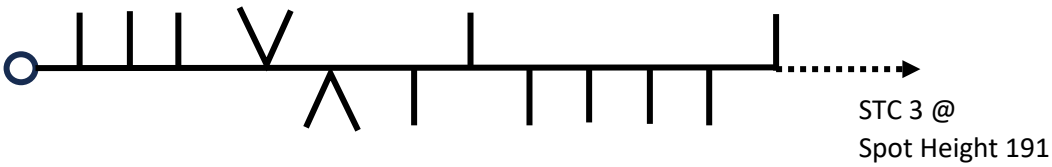

STC 2 - STC 3 C.R.O. (Until final junction)

RC4 List all the spot heights you travel through including the spot height at STC 3
(Do not include Triangulation Pillars)

Hexham & District Motor Club

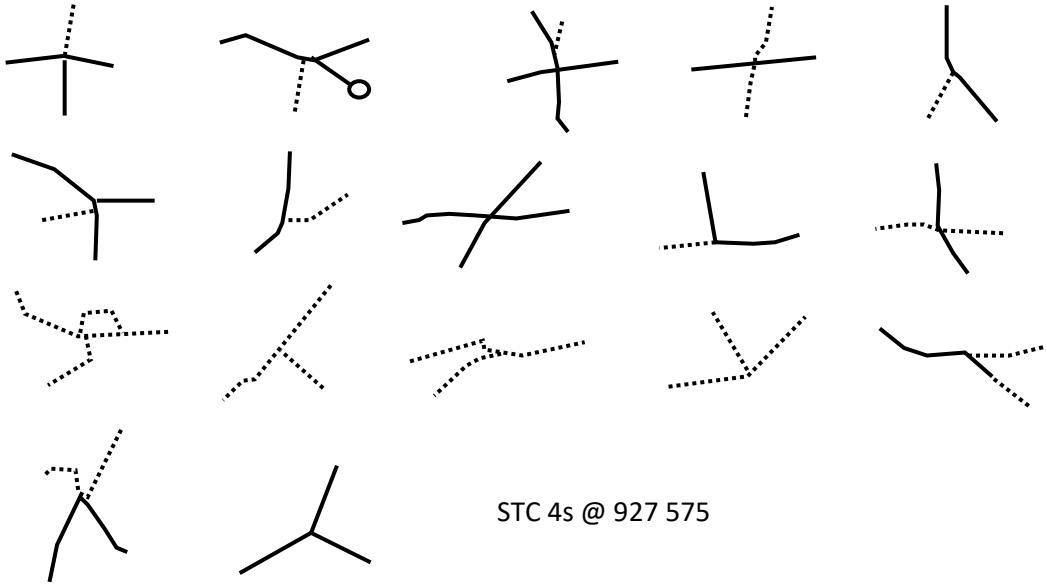

STC 3 - STC 4s C.A.R.

STC 4s @ 927 575

RC5 How many times do you go stright on at a X roads?

RC6 What colour road are you on when you drive through Devils Water?

Hexham & District Motor Club

STC 4s - STC 5 (Approach from the SSE) C.R.O.

Avoid the following grid references

923 578	921 600	939 581½	
906½ 590	926 605	936 593½	STC 5 @ 959 614

RC7 How many gradients of 14% to 20% do you use in this section?

Hexham & District Motor Club

STC 5 - NTC 6 C.R.O.

Take the shortest route to NTC 6 @ the only junction in GS 97 61

Hexham & District Motor Club

NTC 6 - STC 7s C.R.O.

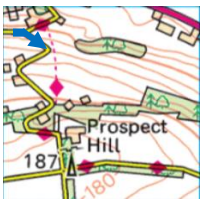

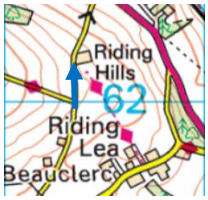

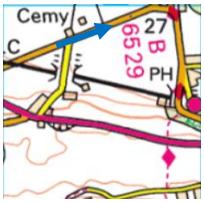

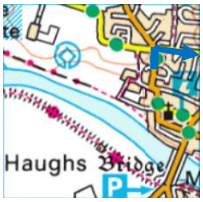

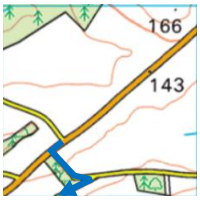

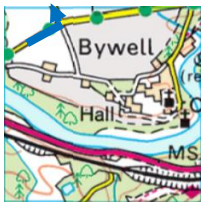

Go via the entire length of each blue arrow on the following map extracts

STC 7s @ 037½ 637

RC8 How many gradients of 14% to 20% do you use in this section?

RC9 When you travelled over the railway line, was it using a bridge or a level crossing?

RC10 List the spot heights you pass through on this section?

Hexham & District Motor Club

STC 7s - MTC 8 C.R.O.

Take the shortest route to MTC 8 @ Waterloo in GS 0373

You must also obey the four the rules detailed below

1) Use no more than 400m of B-Road

2) Only pass through spot heights that are odd numbers

3) Use the longest possible route in GS 03 64

4) Do not cross grid line 03

RC11 What is the first letter you pass through?

RC12 How many green dots do you pass through?